Draw The Hands Of A Clock: Quarter Hour

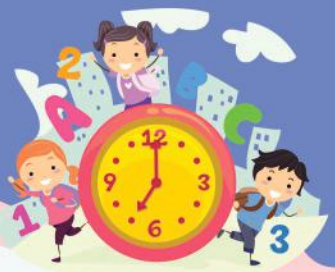

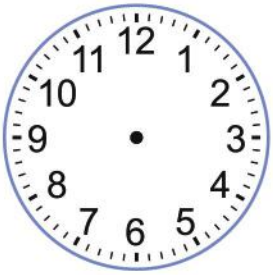

In the given table, read the time mentioned on the right-hand column and draw the hour and minute hands in the images of the clocks.

12:45

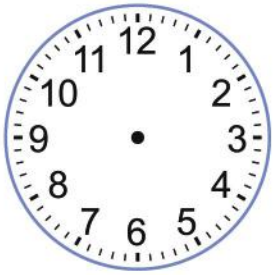

1:45

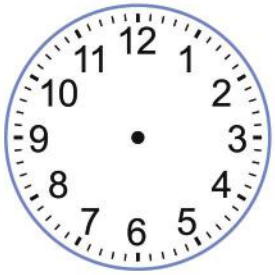

2:15

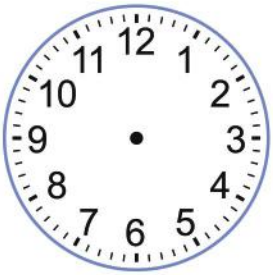

4:45

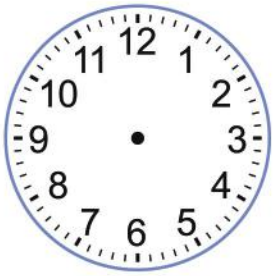

3:15

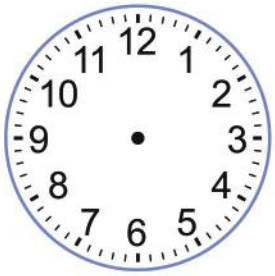

5:45

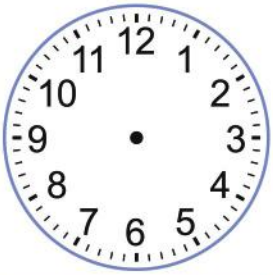

7:15

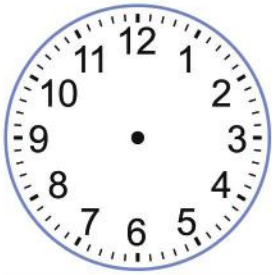

6:45

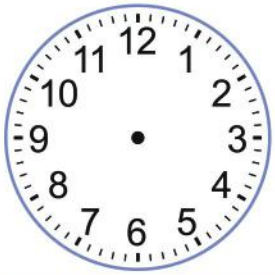

8:15

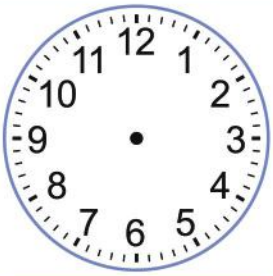

9:45

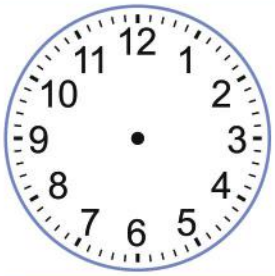

11:15

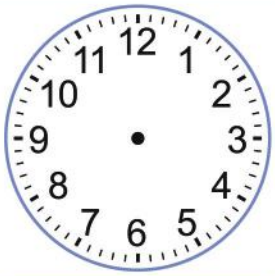

12:15