Learning Volume In Measuring Cups

In the following images, color the measuring cup up to the level indicated under the image. The first one is solved as an example for you.

Activity 1

1

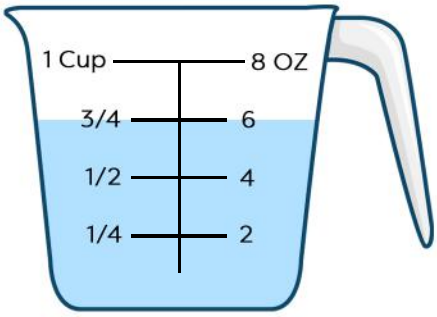

3/4th Cup

2

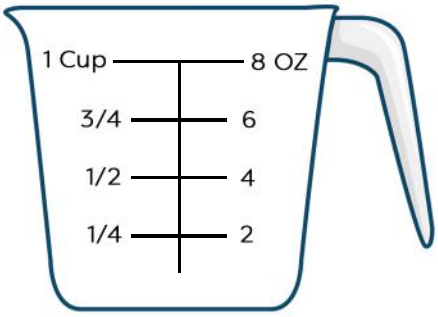

1 Cup

3

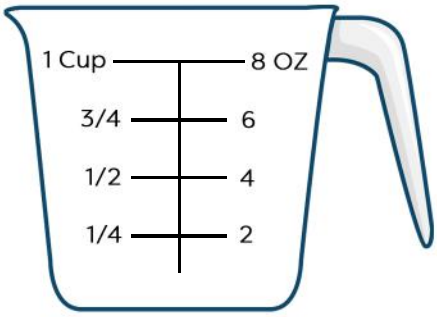

4 OZ

4

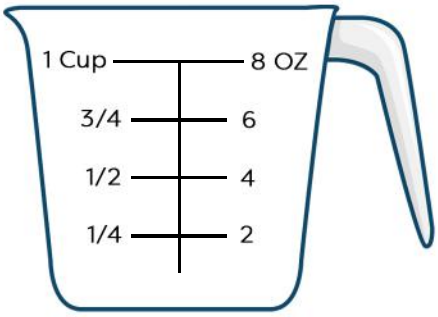

1/2 Cup

5

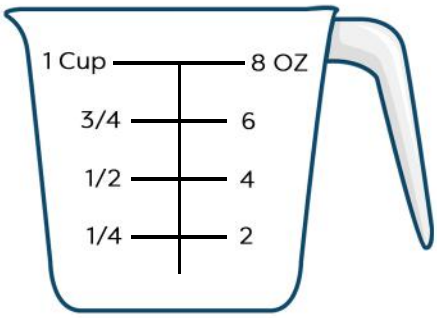

1/4 Cup

6

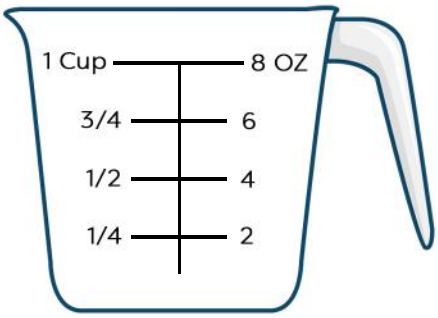

8 OZ

7

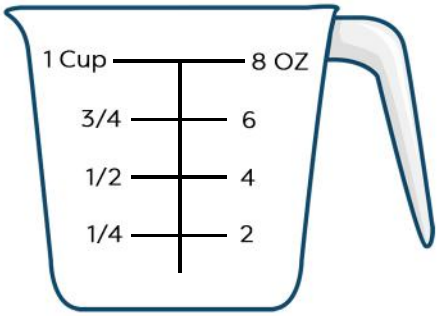

6 OZ

Write the quantity in each cup, in oz as well as cups, under each image. We have solved the first one as an illustration for you.

Activity 2

1

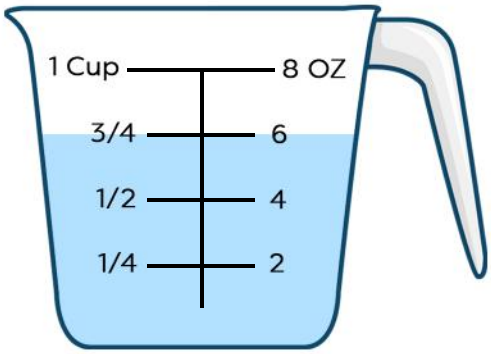

3/4th Cup

6 OZ

2

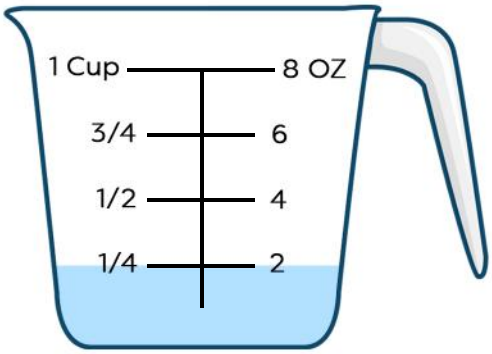

_____ Cup

_____ OZ

3

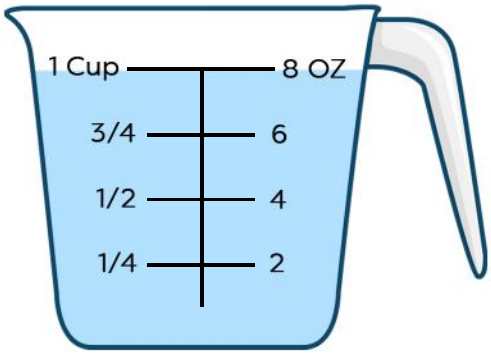

_____ Cup

_____ OZ

4

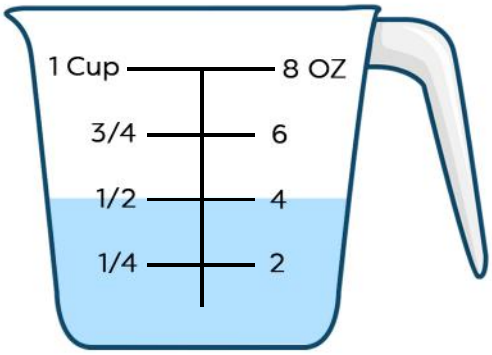

_____ Cup

_____ OZ