Measurement: Ounces And Pounds

Mention the approximate weight of the objects given in the left-hand column.

Table A	
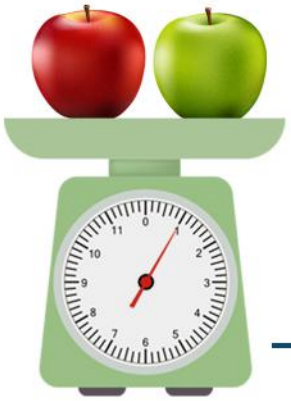 _____ pounds	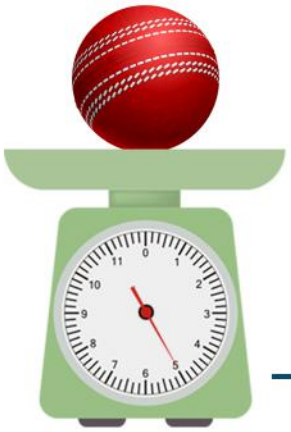 _____ pounds
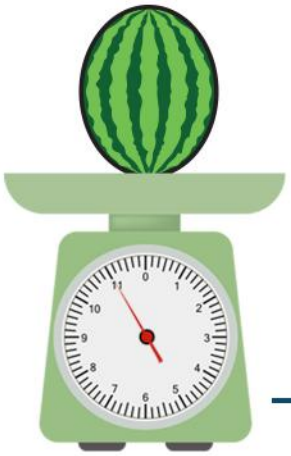 _____ pounds	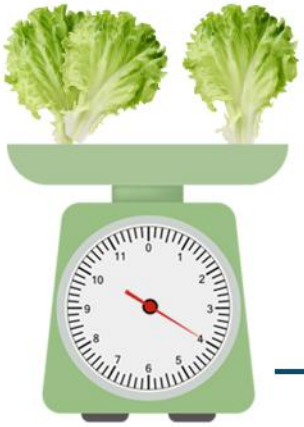 _____ pounds
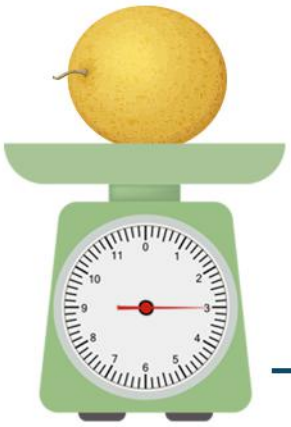 _____ pounds	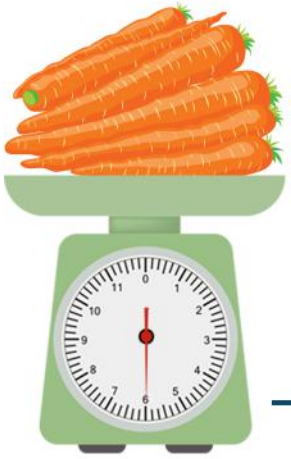 _____ pounds

Look at the image given in the left-hand column and mention the weight in the provided space.

Table B

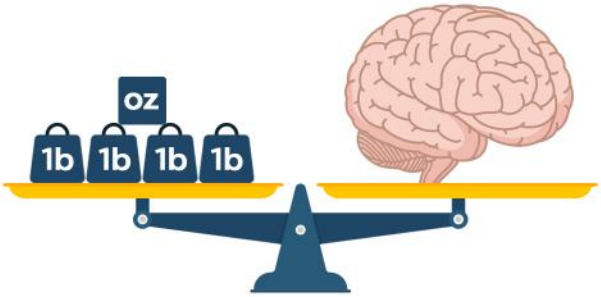 _____ pounds_____oz	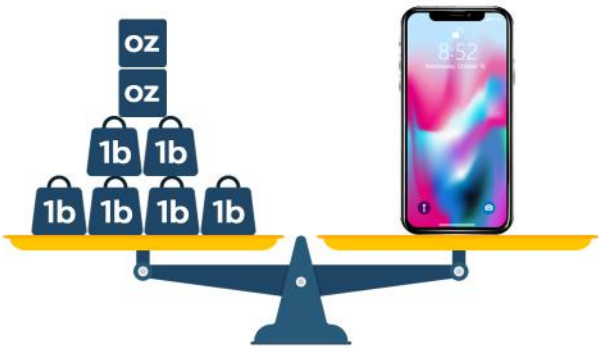 _____ pounds_____oz
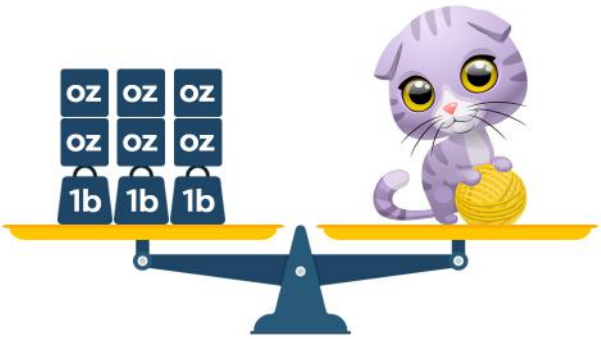 _____ pounds_____oz	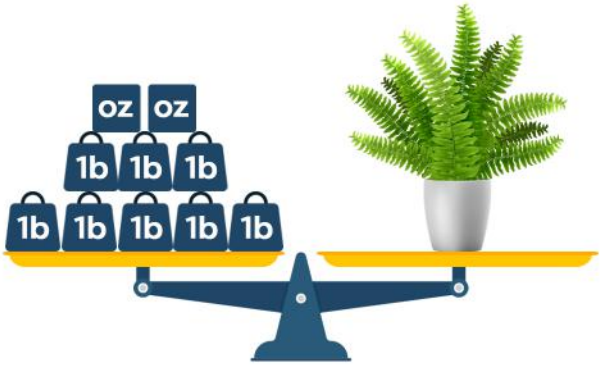 _____ pounds_____oz
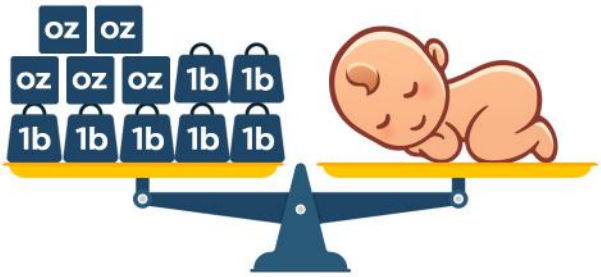 _____ pounds_____oz	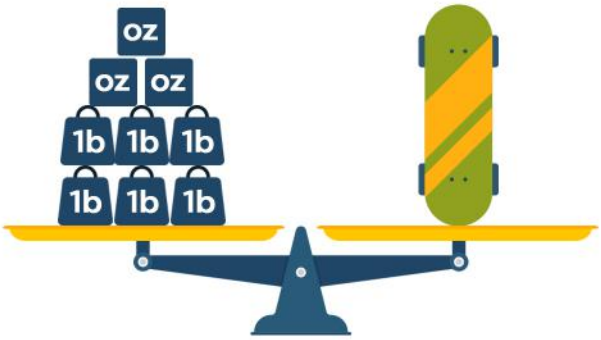 _____ pounds_____oz